Cambridge Assessment International Education
Cambridge International General Certificate of Secondary Education

GEOGRAPHY **0460/41**

Paper 4 Alternative to Coursework **May/June 2019**

INSERT

1 hour 30 minutes

7121089852-I

READ THESE INSTRUCTIONS FIRST

The Insert contains Figs. 1.1 and 1.4 and Tables 1.2 and 1.3 for Question 1, and Tables 2.1, 2.2 and 2.3 and Fig. 2.2 for Question 2.

The Insert is **not** required by the Examiner.

This syllabus is regulated for use in England, Wales and Northern Ireland as a Cambridge International Level 1/Level 2 Certificate.

This document consists of **7** printed pages and **1** blank page.

DC (KS/TP) 162997/5
© UCLES 2019

Cambridge Assessment International Education

https://xtremepape.rs/

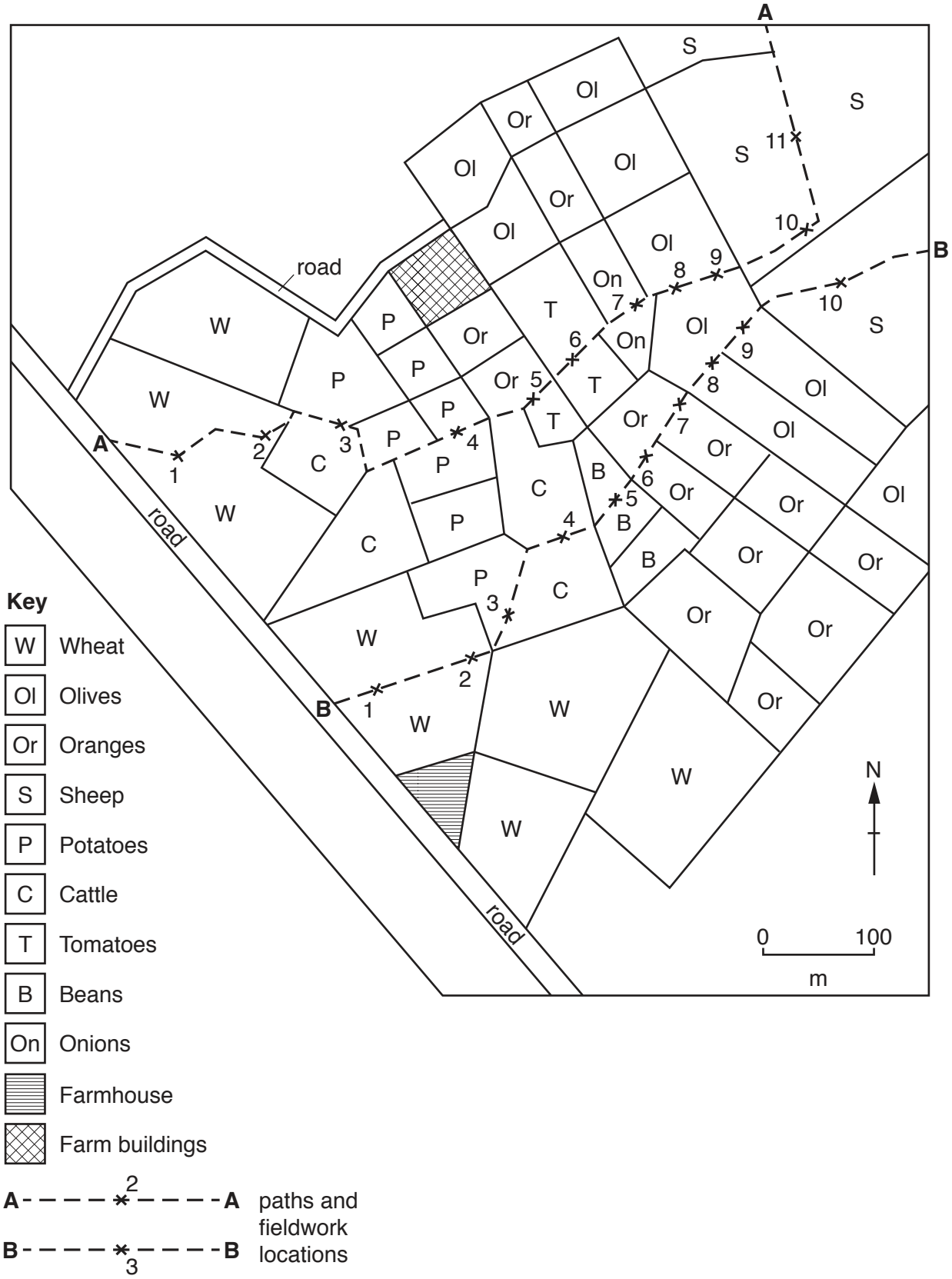

Fig. 1.1 for Question 1

Land use on the farm

https://xtremepape.rs/

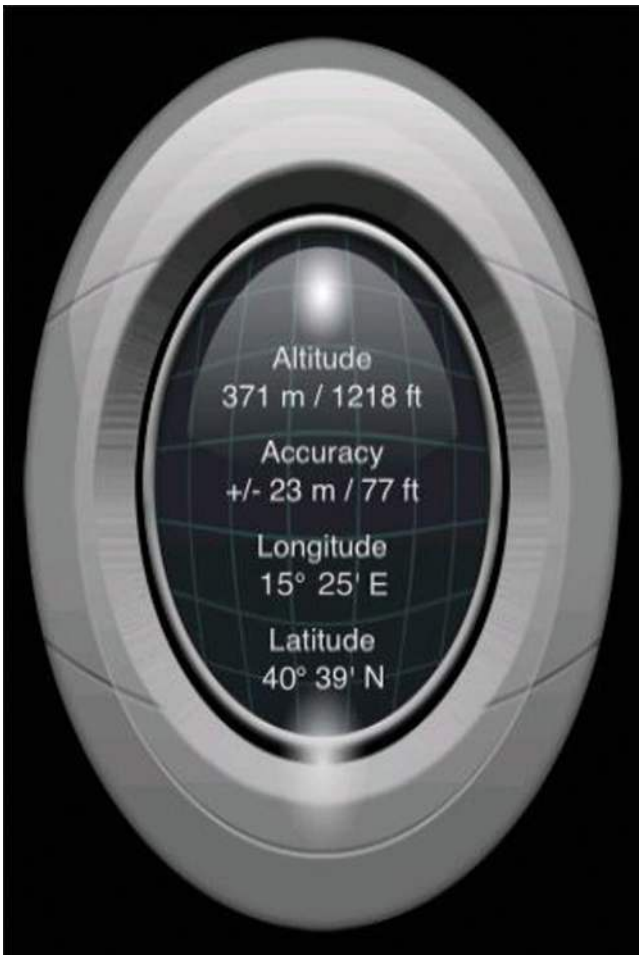

Fig. 1.4 for Question 1

Cell (mobile) phone screen

https://xtremepape.rs/

Table 1.2 for Question 1

Results of fieldwork

Path A

Fieldwork location	Land use in the field	Height of land (m)	Angle of slope (degrees)
1	Wheat	57	2
2	Wheat	59	2
3	Cattle	66	3
4	Potatoes	71	2
5	Oranges	75	4
6	Tomatoes	78	5
7	Onions	89	7
8	Olives	104	9
9	Olives	126	16
10	Sheep	153	25
11	Sheep	176	23

Path B

Fieldwork location	Land use in the field	Height of land (m)	Angle of slope (degrees)
1	Wheat	56	3
2	Wheat	63	4
3	Potatoes	66	6
4	Cattle	70	4
5	Beans	74	7
6	Oranges	75	8
7	Oranges	77	8
8	Olives	96	12
9	Olives	119	13
10	Sheep	142	19

© UCLES 2019

https://xtremepape.rs/

Table 1.3 for Question 1

Field size and labour requirements

Land use in the field	Average field size (hectares)	Labour needed (hours per hectare per year)
Sheep	8.3	4
Wheat	**7.0**	**7**
Cattle	6.2	6
Olives	**3.9**	**9**
Beans	3.3	13
Onions	3.1	17
Tomatoes	2.9	19
Oranges	2.5	13
Potatoes	2.2	16

© UCLES 2019

https://xtremepape.rs/

Table 2.1 for Question 2

Results at site 5

Distance across channel (m)	0.5	1	1.5	2	2.5	3	3.5	4	4.5	5	5.5	6
Depth of river (m)	0.15	**0.25**	**0.27**	**0.21**	0.16	0.18	0.16	0.13	0.11	0.07	0.05	0.02

Table 2.2 for Question 2

Wetted perimeter

Site	Distance downstream from source (km)	Group A wetted perimeter calculation (m)	Group B wetted perimeter measurement (m)
1	0.5	1.75	1.8
2	2.1	3.25	3.6
3	7.4	4.0	3.5
4	11.3	6.3	6.9
5	15	6.9	6.6

Table 2.3 for Question 2

Average velocity

Site	Average velocity (m/sec)
1	0.29
2	0.58
3	0.46
4	0.39
5	**0.67**

© UCLES 2019

https://xtremepape.rs/

Fig. 2.2 for Question 2

Measuring the wetted perimeter

Wetted perimeter can be measured using a rope or tape measure, which should be stretched across the river bed from one bank to the other.

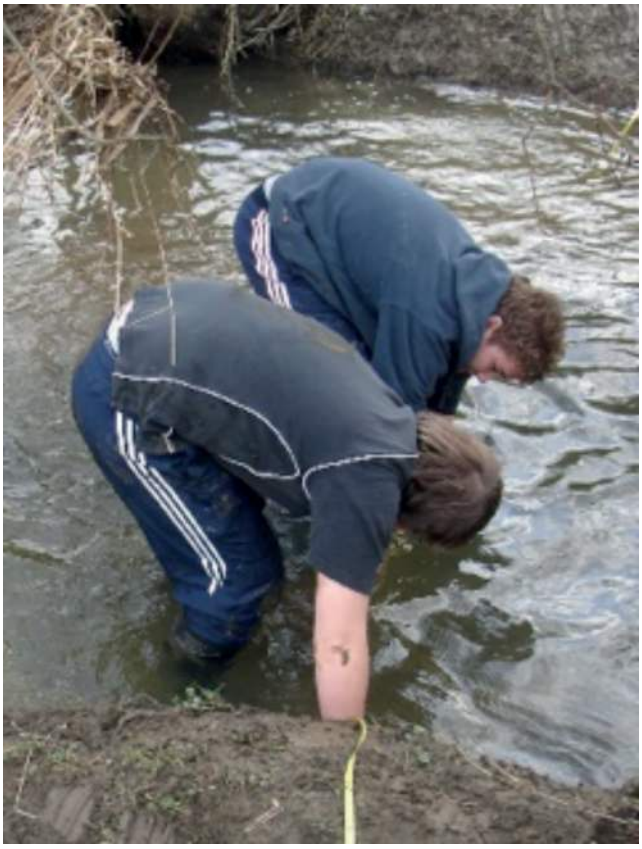

Measuring the wetted perimeter

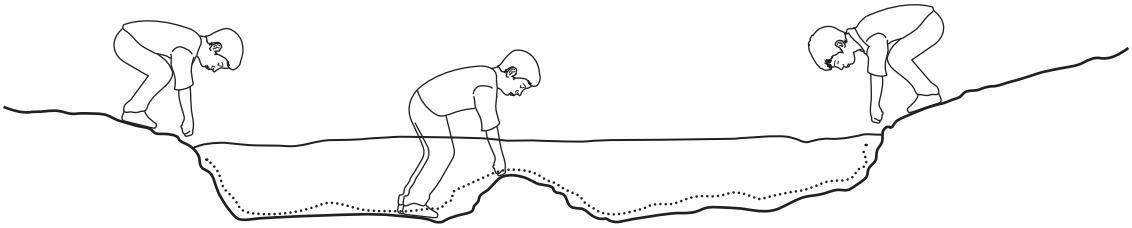

https://xtremepape.rs/

BLANK PAGE

Permission to reproduce items where third-party owned material protected by copyright is included has been sought and cleared where possible. Every reasonable effort has been made by the publisher (UCLES) to trace copyright holders, but if any items requiring clearance have unwittingly been included, the publisher will be pleased to make amends at the earliest possible opportunity.

To avoid the issue of disclosure of answer-related information to candidates, all copyright acknowledgements are reproduced online in the Cambridge Assessment International Education Copyright Acknowledgements Booklet. This is produced for each series of examinations and is freely available to download at www.cambridgeinternational.org after the live examination series.

Cambridge Assessment International Education is part of the Cambridge Assessment Group. Cambridge Assessment is the brand name of the University of Cambridge Local Examinations Syndicate (UCLES), which itself is a department of the University of Cambridge.

© UCLES 2019

https://xtremepape.rs/